6 Dreiecke zeichnen

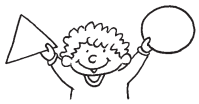

1 **Zeichne die Dreiecke genau nach.**

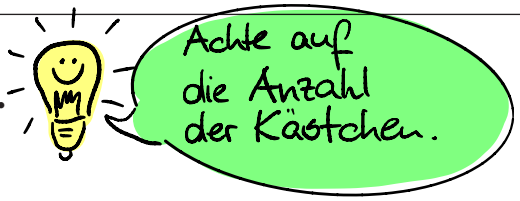

a)

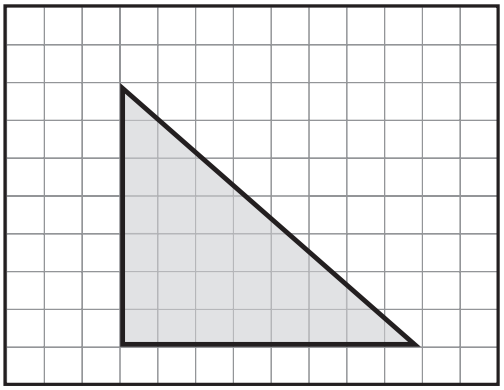

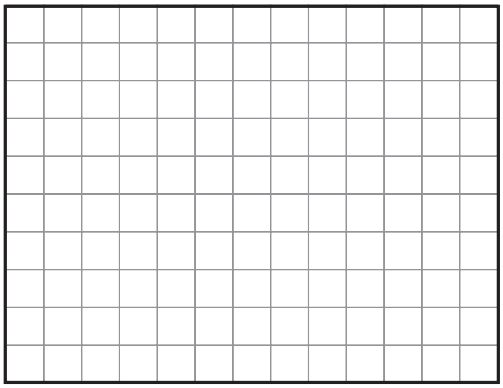

b)

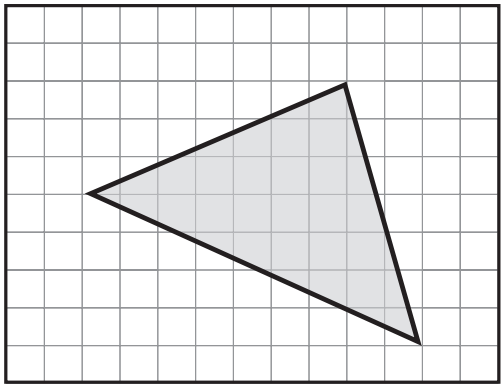

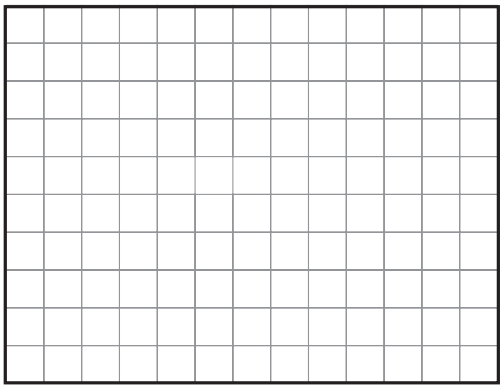

2

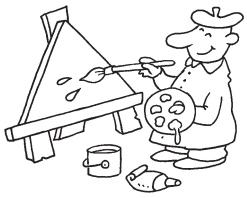

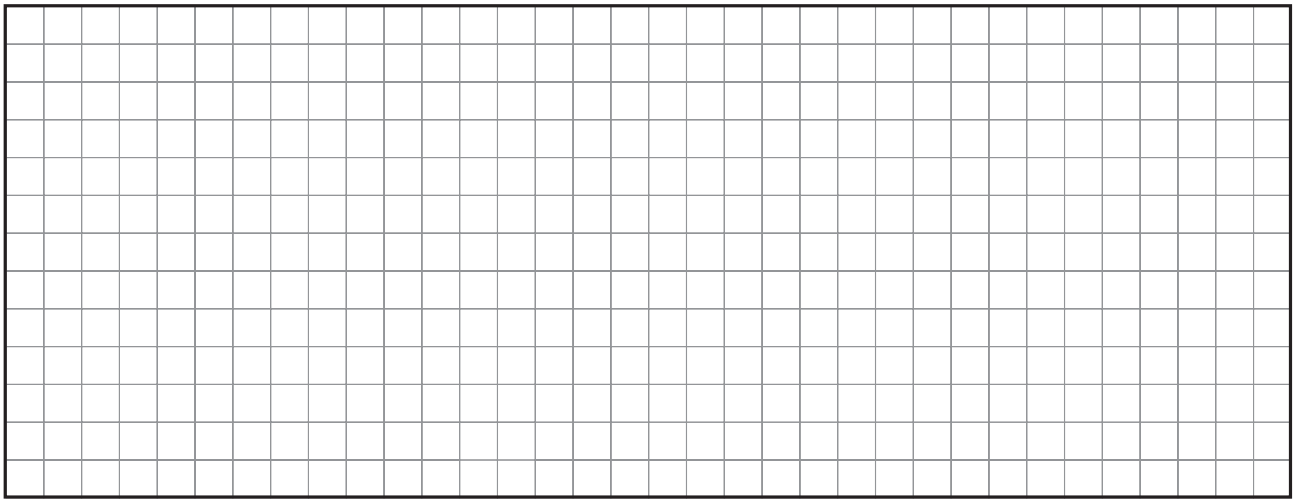

Zeichne 4 Dreiecke, die verschieden groß sind.

E. Dinges / S. Petersen: Größen anschaulich – Flächen, Gewichte, Hohlmaße
© Persen Verlag