Aufgabe 1

Kannst du die Figuren mit den gleichen Flächeninhalten finden?
Es gibt insgesamt 4 Paare, die gefunden werden können.

Tipp: *Teile alle Figuren in gleich große Vierecke ein!*

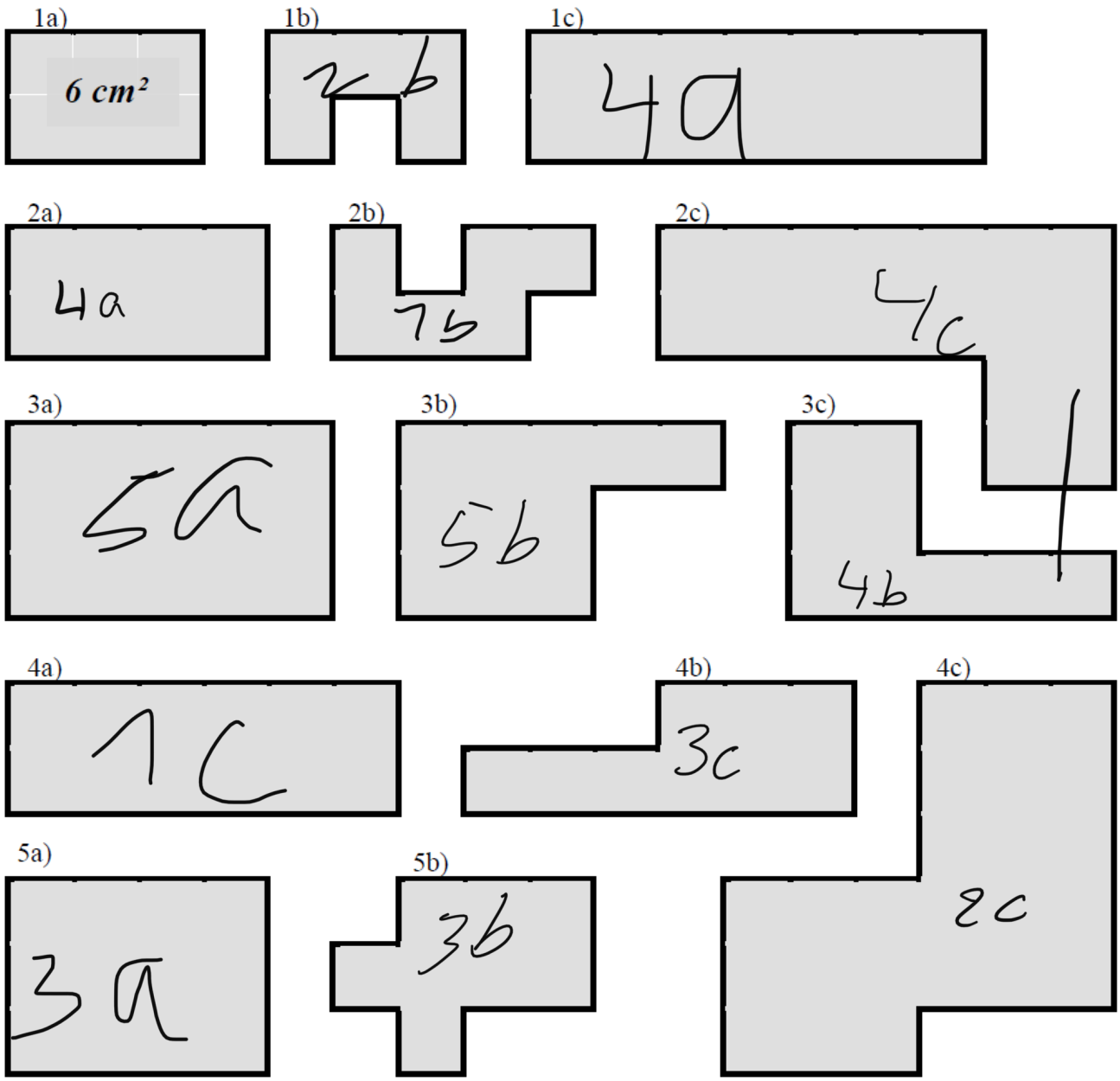